## Plant disease

## Q1.

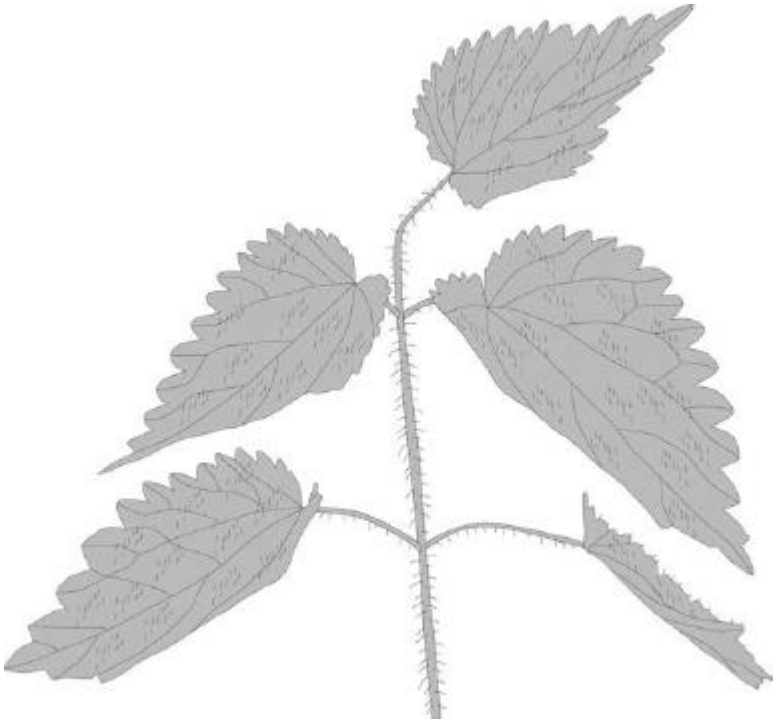

**Figure 1**

Plants have adaptations to help defend themselves and to help them survive.

**Figure 1** shows a nettle plant.

(a) Explain how the nettle is adapted for defence and protection.

_____

_____

_____

_____

_____

_____

_____

_____

**(3)**

(b)

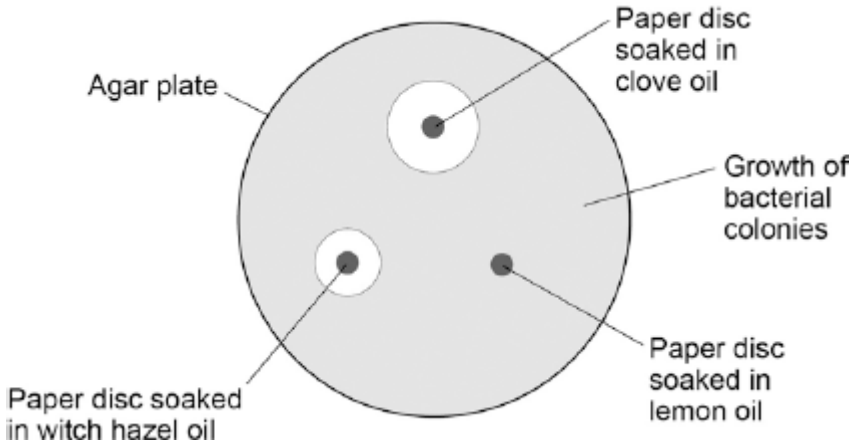

**Figure 2**

Witch hazel is another plant adapted for defence.

Witch hazel produces oil with antiseptic properties. The oil prevents bacteria from attacking the plant.

A student investigated how effective three different plant oils were at preventing the

growth of bacteria.

**Figure 2** shows the results.

Which plant oil is the most effective at preventing the growth of bacteria?

Give a reason for your answer.

Oil _____

Reason _____

_____

**(2)**

(c) The student tested tea tree oil using the same method.

The results showed tea tree oil was the most effective at preventing bacterial growth.

The student concluded that tea tree oil could be used to treat bacterial infections instead of antibiotics.

Give **one** reason why this is **not** a valid conclusion.

_____

_____

**(1)**

**(Total 6 marks)**

## Q2.

To be healthy, plants need the right amount of mineral ions from the soil.

The diagram below shows four plants.

The plants were grown in four different growing conditions:

- sunny area, with nitrate and magnesium added to the soil
- sunny area, with magnesium but **no** nitrate added to the soil
- sunny area, with nitrate but **no** magnesium added to the soil

- dark area, with nitrate and magnesium added to the soil.

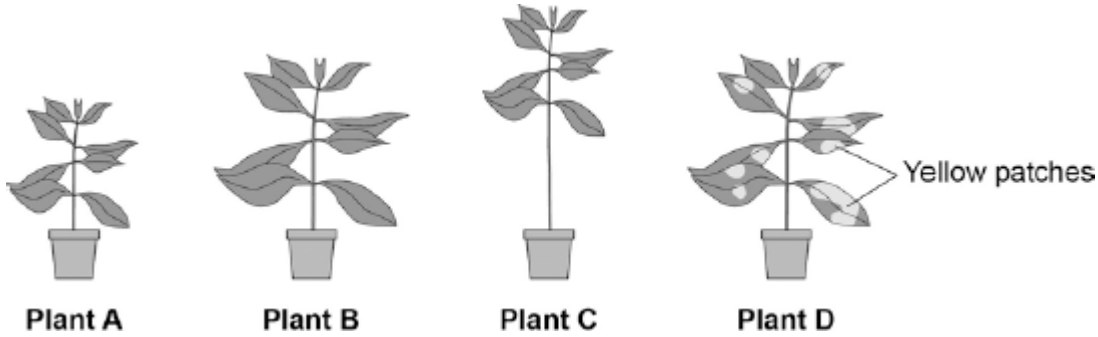


(a) Which plant was grown with no **nitrate?**

Tick **one** box.

**A** ☐ **B** ☐ **C** ☐ **D** ☐

**(1)**

(b) Which plant was grown with no **magnesium?**

Tick **one** box.

**A** ☐ **B** ☐ **C** ☐ **D** ☐

**(1)**

(c) Give **one** variable that was kept constant in this experiment.

_____

_____

**(1)**

(d) Plants need other minerals for healthy growth such as potassium ions and phosphate ions.

A farmer wanted to compare the percentage of minerals in two types of manure.

- Cow manure from her own farm.
- Chicken manure pellets she could buy.

The table below shows data for each type of manure.

| | **Phosphate ions in %** | **Potassium ions in %** |
|---|---|---|
| Cow manure | 0.4 | 0.5 |
| Chicken manure pellets | 2.5 | 2.3 |

Suggest **one** advantage and **one** disadvantage of using the chicken manure pellets compared to the cow manure.

Advantage _____

_____

Disadvantage _____

_____

**(2)**

**(Total 5 marks)**

## Q3.

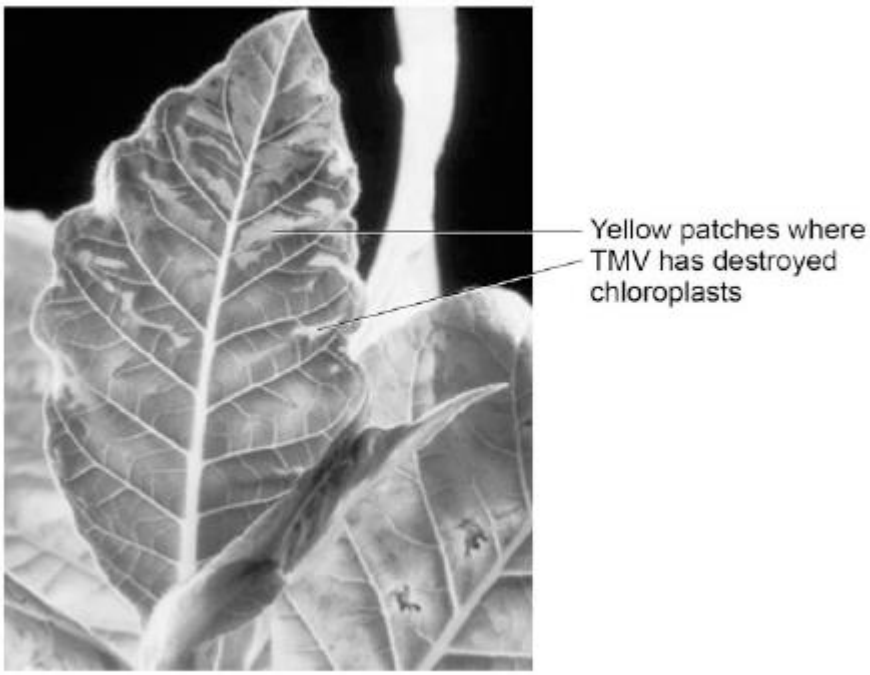

Tobacco mosaic virus (TMV) is a disease affecting plants.

The diagram below shows a leaf infected with TMV.

© Nigel Cattlin/Visuals Unlimited/Getty Images

(a) All tools should be washed in disinfectant after using them on plants infected with TMV.

Suggest why.

_____

_____

**(1)**

(b) Scientists produced a single plant that contained a TMV-resistant gene.

Suggest how scientists can use this plant to produce **many** plants with the TMV-resistant gene.

_____

_____

**(1)**

(c) Some plants produce fruits which contain glucose.

Describe how you would test for the presence of glucose in fruit.

_____

_____

_____

_____

**(2)**

(d) TMV can cause plants to produce less chlorophyll.

This causes leaf discoloration.

Explain why plants with TMV have stunted growth.

_____

_____

_____

_____

_____

_____

_____

_____

_____

_____

**(4)**

**(Total 8 marks)**

## Q4.

A gardener is looking at the plants in his greenhouse.

(a) Some of the plants have a disease.

Give **two** ways the gardener could identify the pathogen infecting the plants.

1. _____

_____

2. _____

_____

**(2)**

(b) Plants can become unhealthy if they do not have essential mineral ions.

Describe the appearance of plants with:

- **nitrate** deficiency
- **magnesium** deficiency.

Nitrate deficiency _____

_____

Magnesium deficiency _____

_____

**(2)**

(c) Plants need other mineral ions.

- Potassium ions are needed for healthy root growth.
- Phosphate ions are needed for healthy flowers and fruits.

The gardener makes his own garden compost.

The percentage (%) of minerals in his compost was compared with two fertilisers he could buy.

The data are shown in the table below.

| | **Percentage (%) mineral content** | | | |
|---|---|---|---|---|
| | **Nitrate ions** | **Phosphate ions** | **Potassium ions** | **Cost in £ / kg** |
| **Garden compost** | 0.5 | 0.3 | 0.8 | 0.00 |
| **Fertiliser S** | 5.0 | 1.3 | 6.6 | 4.99 |
| **Fertiliser T** | 3.0 | 12.0 | 6.0 | 9.99 |

The gardener buys Fertiliser **S**.

Explain why he chose Fertiliser **S**.

_____

_____

_____

_____

_____

_____

_____

**(4)**
**(Total 8 marks)**

## Q5.

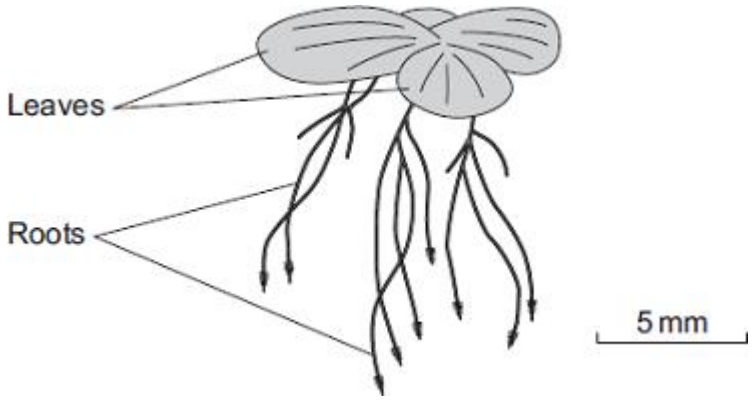

Duckweed is a plant. Duckweed grows in ponds. The leaves of duckweed float on the surface of the water and its roots hang down in the water.

The drawing shows a duckweed plant.

(a) Duckweed roots absorb nitrate ions from the water.
The nitrate ions help the duckweed to grow.

Draw a ring around the correct answer to complete the sentence.

Duckweed needs nitrate ions to make

- carbohydrate.
- fat.
- protein.

**(1)**

(b) Some students grew duckweed plants in three different solutions of mineral ions, **A**, **B** and **C**, and in distilled water (**D**).

**Table 1** shows the concentrations of mineral ions in each of **A**, **B**, **C** and **D** at the start of the investigation.

**Table 1**

| **Mineral ion** | **Concentration of mineral ions in mg per $dm^3$ at the start of the investigation** | | | |
|---|---|---|---|---|
| | **A** | **B** | **C** | **D** |

| | | | | |
|---|---|---|---|---|
| Nitrate | 1000 | 4 | 4 | 0 |
| Phosphate | 300 | 0 | 0 | 0 |
| Magnesium | 200 | 84 | 24 | 0 |

The students counted the number of duckweed leaves in **A**, **B**, **C** and **D** at the start of the investigation and after 28 days.

**Table 2** shows their results.

**Table 2**

| | **A** | **B** | **C** | **D** |
|---|---|---|---|---|
| **Number of leaves at start** | 4 | 4 | 4 | 4 |
| **Number of leaves after 28 days** | 50 | 27 | 14 | 6 |

(i) Using **Table 1** and **Table 2**, describe the effect of magnesium ions on the growth of duckweed.

_____

_____

**(1)**

(ii) Solution **A** contained the highest concentration of nitrate ions.

One student said, 'The results show that nitrate ions are needed for the growth of duckweed.'

What evidence in **Table 2** supports what the student said?

_____

_____

**(1)**

(c) The students measured the growth of the duckweed by counting the number of leaves.

(i) Suggest a better method of measuring the growth of the duckweed.

_____

_____

**(1)**

(ii) Suggest why your method is better than the students' method.

_____

_____

**(1)**

**(Total 5 marks)**

## Q6.

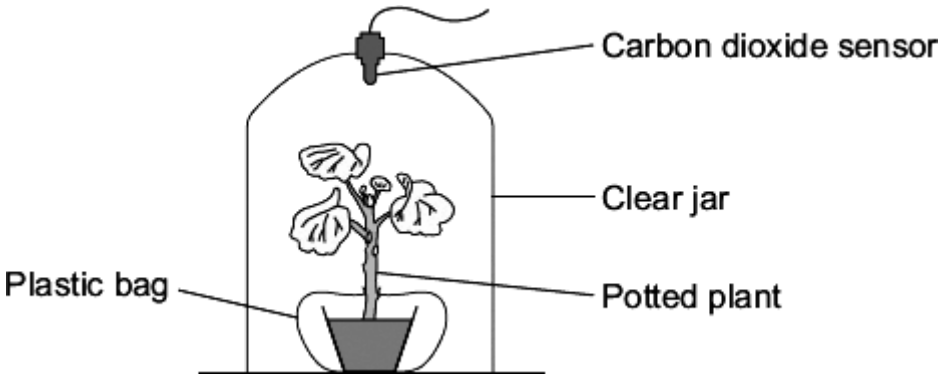

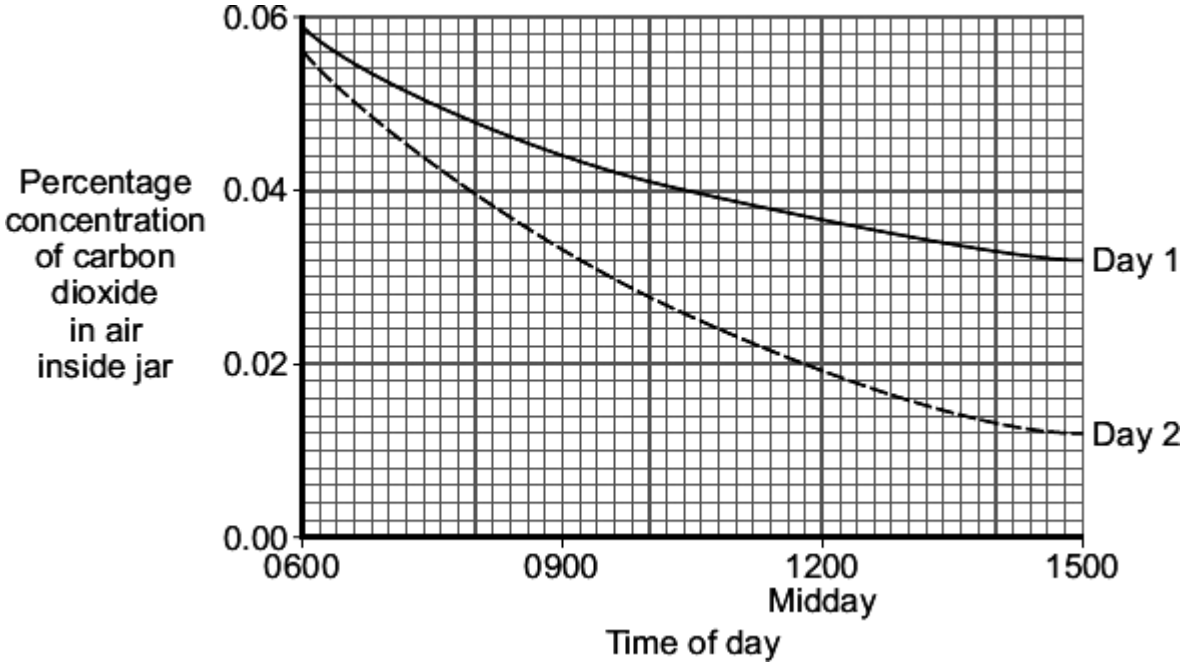

A student measured the concentration of carbon dioxide in the air around a potted plant on two different days.

The diagram shows the student's apparatus.

There was a plastic bag round the plant pot to stop microorganisms in the soil affecting the concentration of gases in the air inside the jar.

The apparatus was put near a window.

The graph shows the results.

(a) **Day 1** was cloudier than **Day 2.**

What evidence from the graph shows that **Day 1** was cloudier?

Explain your answer.

_____

_____

_____

_____

**(2)**

(b) A potted plant sometimes develops yellow leaves.

The development of yellow leaves could be due to the lack of a mineral ion.

Suggest the mineral ion that could be lacking.

_____

**(1)**

**(Total 3 marks)**

## Q7.

People often grow pondweed in fishponds to *oxygenate* the water.

(a) Name the process that the pondweed uses to produce oxygen.

_____

**(1)**

(b)

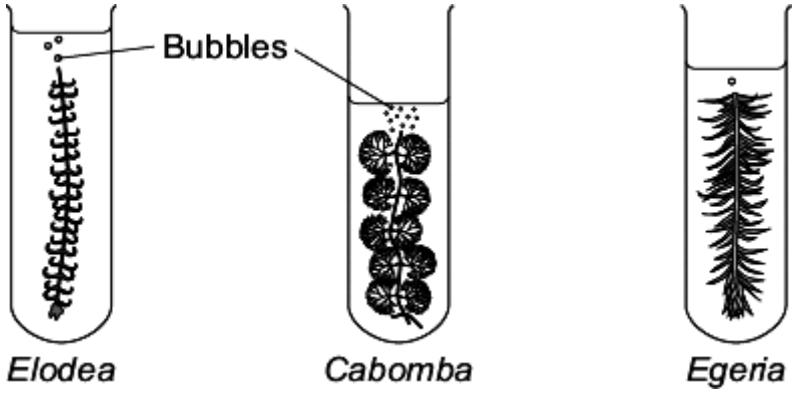

A student investigated oxygen production in three different pondweeds, *Elodea*,*Cabomba* and *Egeria*.

The student:

- cut a piece of pondweed from an *Elodea* plant
- put the pondweed into a tube of water
- counted the bubbles given off in one minute
- did the experiment again using a piece of pondweed from a *Cabomba* plant
- did the experiment a third time using a piece of pondweed from an *Egeria* plant.

The diagram shows the student's investigation.

The table shows the results.

| Pondweed | Number of bubbles produced in 1 minute |
|---|---|
| *Elodea* | 17 |
| *Cabomba* | 28 |

| *Egeria* | 8 |
|---|---|

(i) The student said:

"I suggest that people grow *Cabomba* in garden ponds to oxygenate the water fastest."

Give **three** variables the student should have controlled to make sure his conclusion was valid.

Use information from the student's method and the diagram.

1. _____

_____

2. _____

_____

3. _____

_____

**(3)**

(ii) The three pondweeds all cost about the same.

Suggest **one** other factor that people with fishponds might think about before deciding which type of pondweed to use.

_____

**(1)**

(c) A person grows *Cabomba* in his pond.

The *Cabomba* plants develop yellow leaves.

Which mineral ion would stop the leaves turning yellow?

_____

**(1)**

**(Total 6 marks)**

## Q8.

Plants need mineral ions for healthy growth.

(a) Which part of a plant takes in mineral ions?

Tick (✓) **one** box.

Flower ☐

Leaf ☐

Root ☐

**(1)**

(b) Leaves are usually green.

(i) What is the green substance in leaves?

Draw a ring around your answer.

**chlorophyll** **glucose** **starch**

**(1)**

(ii) The green substance in leaves is important to plants.

Explain why.

_____

_____

_____

_____

**(2)**

(c) A shortage of mineral ions can affect a plant.

Draw **one** line from each mineral ion to the effect of its shortage.

| **Mineral ion** | **Effect of its shortage** |
|---|---|
| | Yellow leaves |
| Magnesium | |
| | Stunted growth |
| Nitrate | |
| | White flowers |

**(2)**

**(Total 6 marks)**